Name: _____

Fraction Shapes

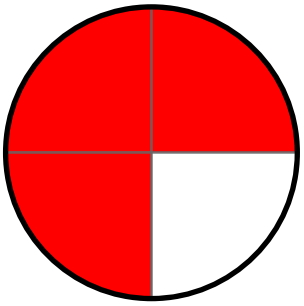

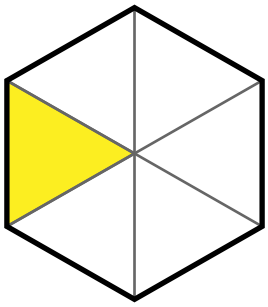

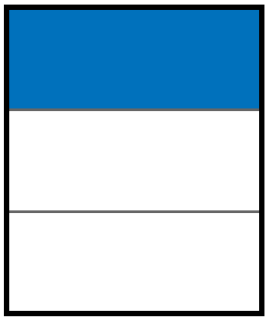

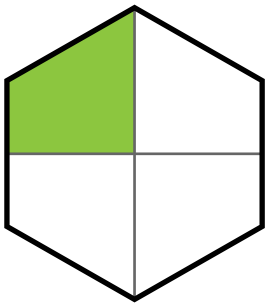

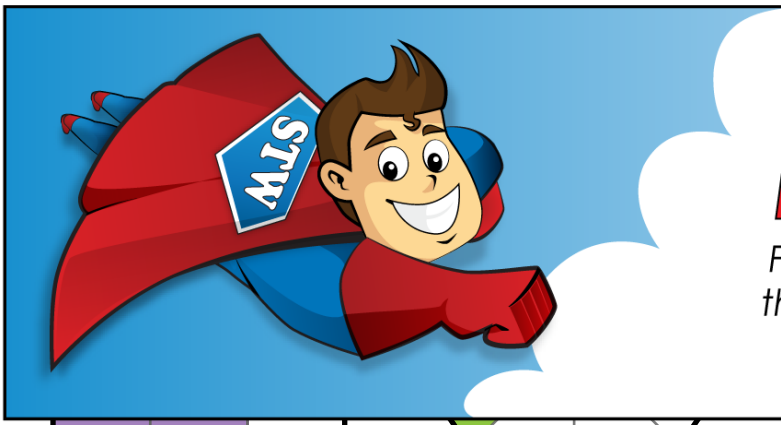

Write the fraction for the shaded area of each shape.

Preview

Please log in to download the printable version of this worksheet.

_____ _____ _____ _____

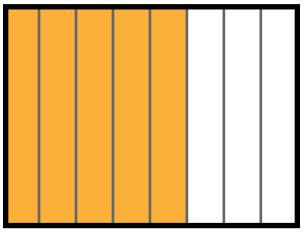

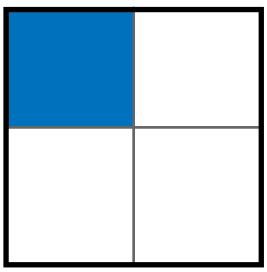

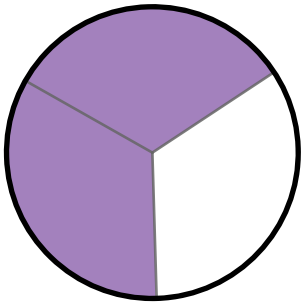

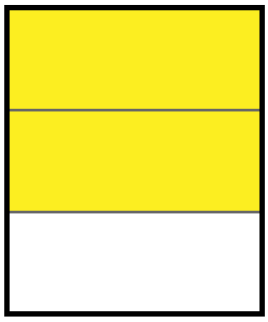

_____ _____ _____ _____

ANSWER KEY

Fraction Shapes

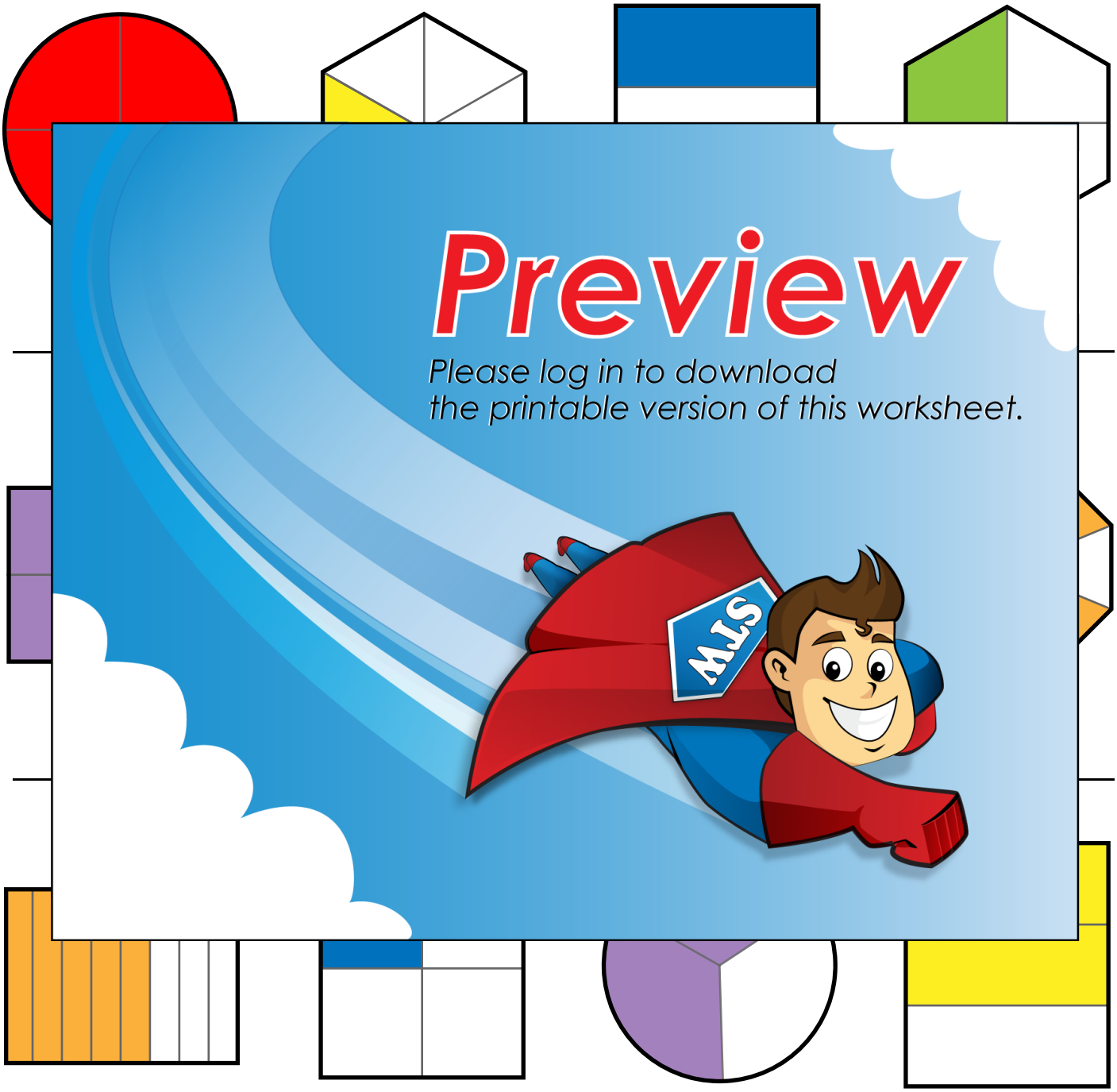

Write the fraction for the shaded area of each shape.

$\frac{5}{8}$ $\frac{1}{4}$ $\frac{2}{3}$ $\frac{2}{3}$

Preview
Please log in to download
the printable version of this worksheet.